NO. 1

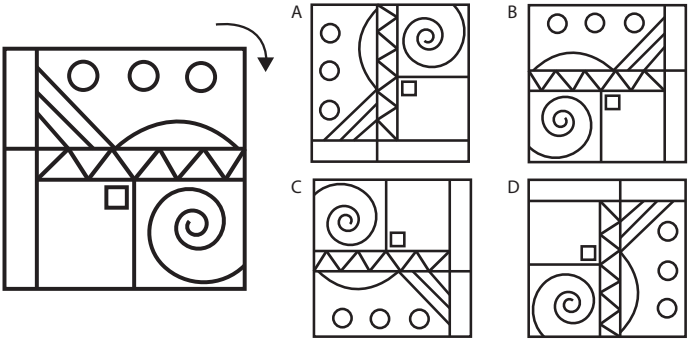

When the shape is rotated 90 ° right, what will the correct answer be?

NO. 2

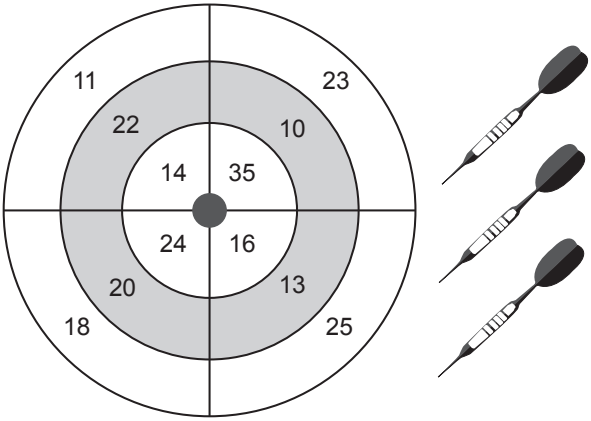

Throw three darts at the board to score a total of 83.

NO. 3

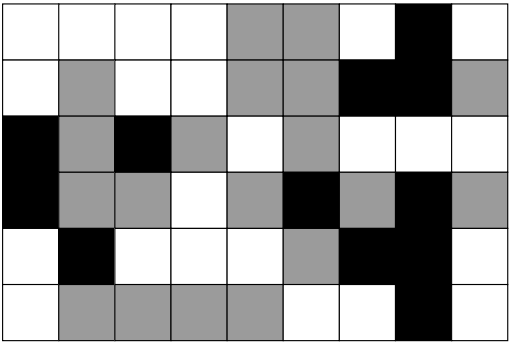

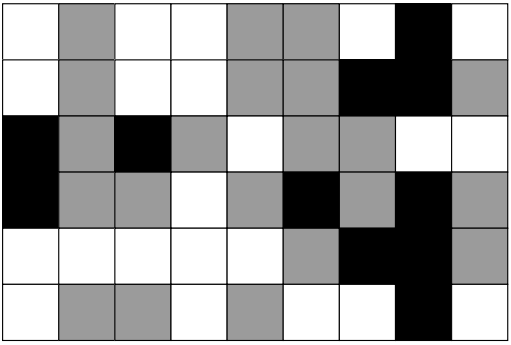

The colour of 5 squares in the first image have changed in the second image. Can you identify all 5 changes in one minute?

NO. 4

Can you guess the well known phrase or saying illustrated by the image below?

ANEKAT